# B.4 Erkennen aller Intervalle innerhalb einer Oktave nach Noten

1

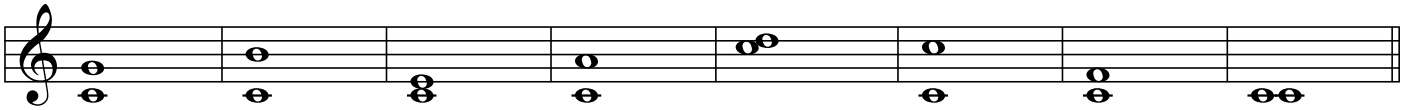

2

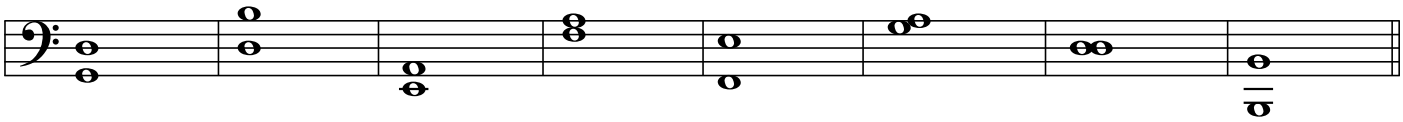

3

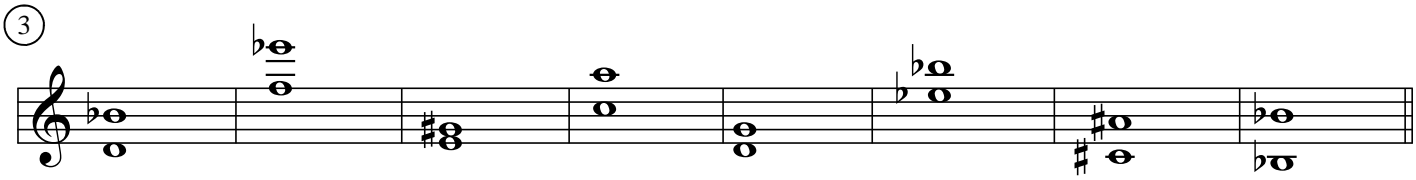

4

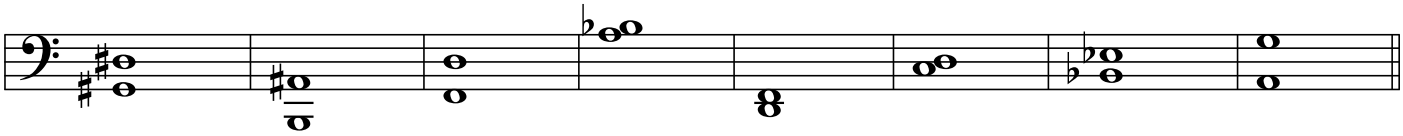

5

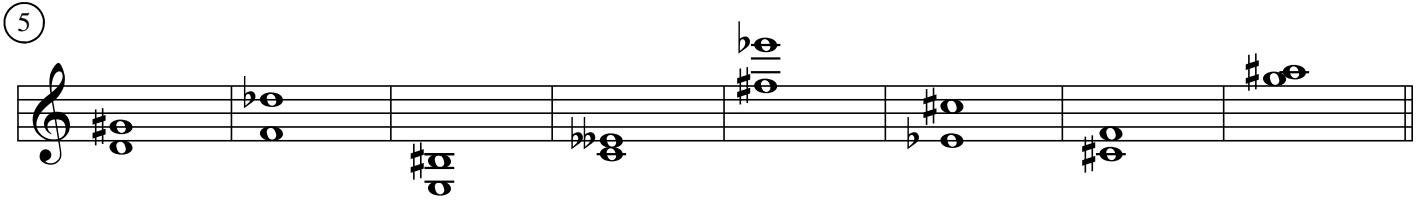

6

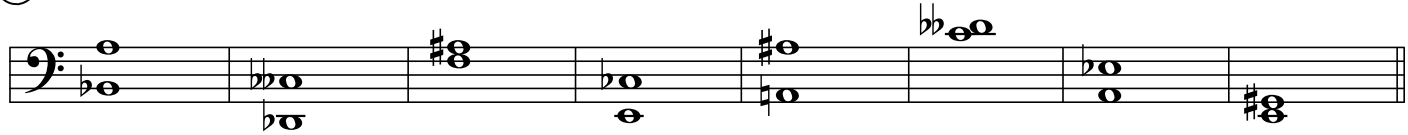

7

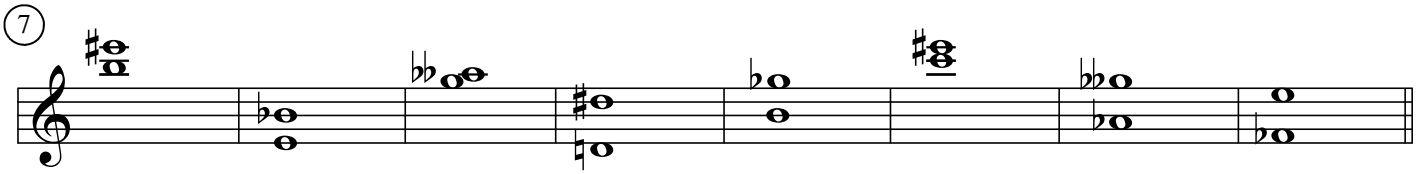

8

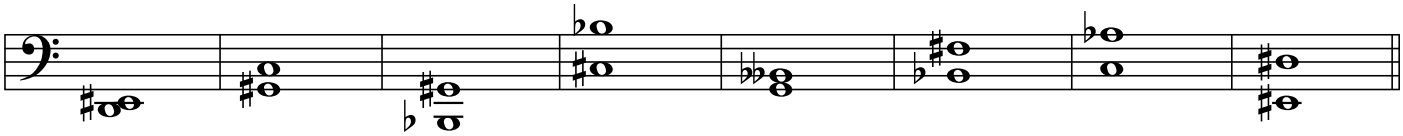